Music Theory Worksheet 7

Annette Mackey

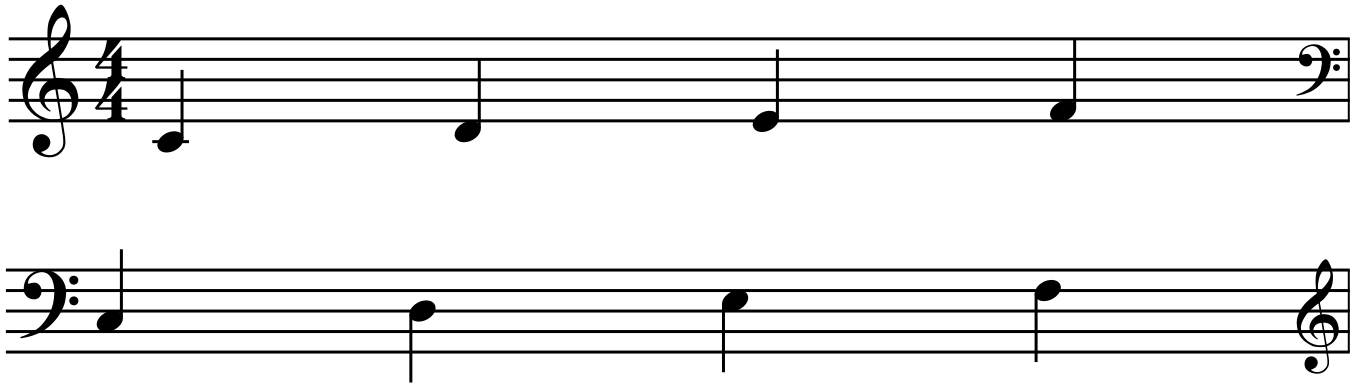

The distance between two notes is measured as "intervals." Stepwise motion, notes that move from a line to a space, or a space to a line, are 2nds. The interval between the two notes is a 2nd. The clef does not affect the interval.

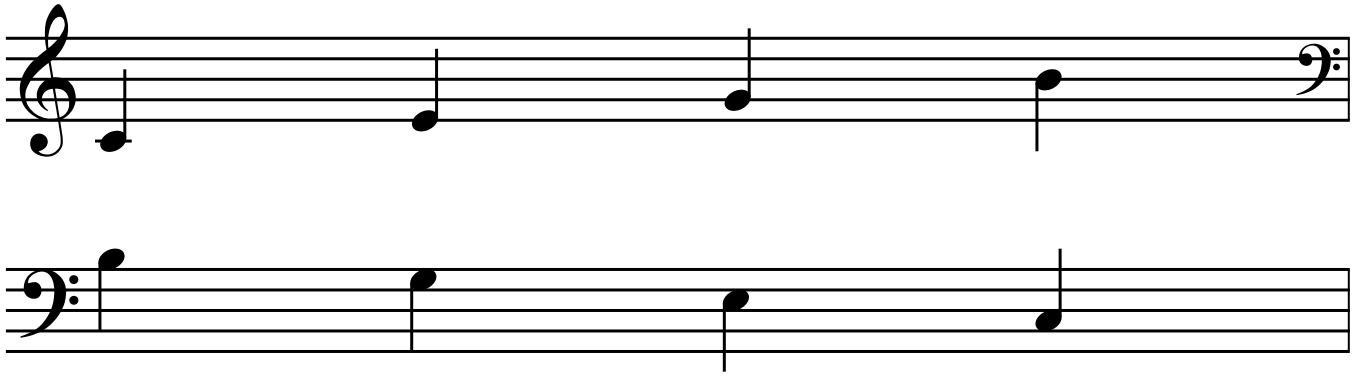

A skip from a line to a line, or a space to a space is measured as a 3rd. The interval between the notes is a 3rd.

The above intervals ABOVE are melodic because they sound one at a time.

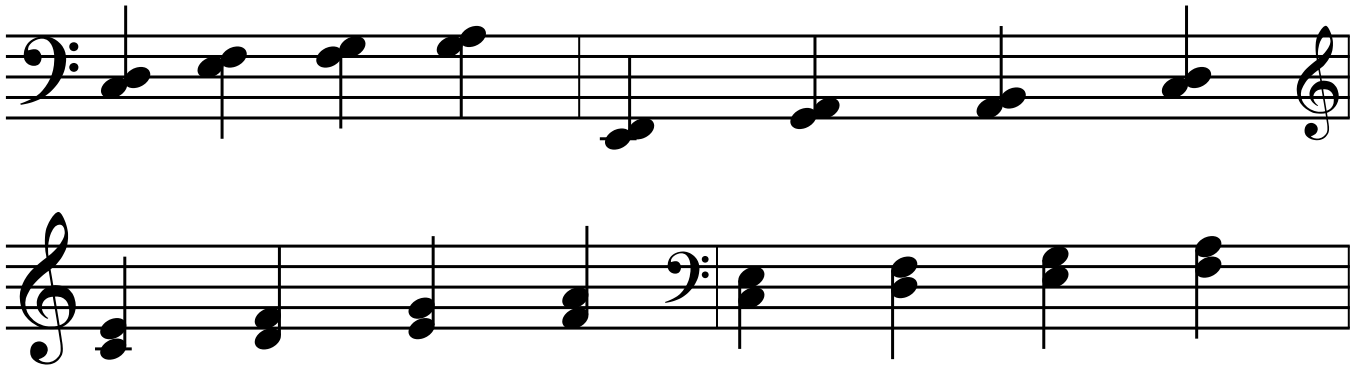

The intervals BELOW are harmonic because they sound at the same time.

©2011 by Annette Mackey
This and other music by Annette Mackey may be downloaded at:
http://www.annettemackey.com

Identify the intervals below as either a 2nd or a 3rd, or same note. Write your answers beneath each note.

Melodic Intervals

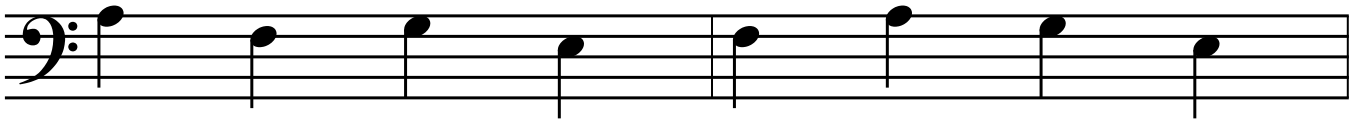

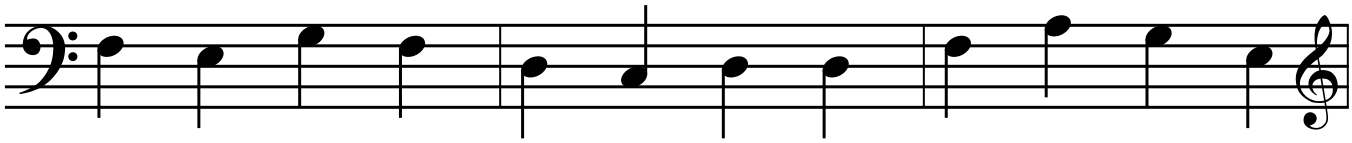

Harmonic Intervals

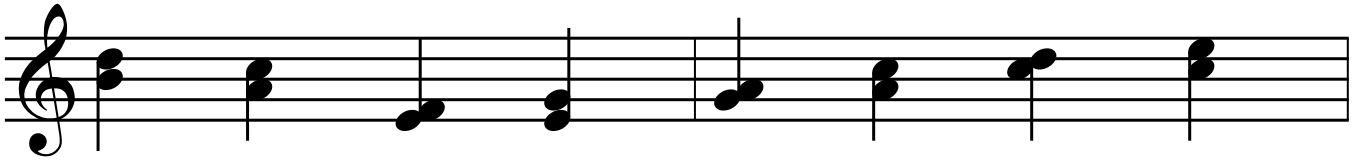

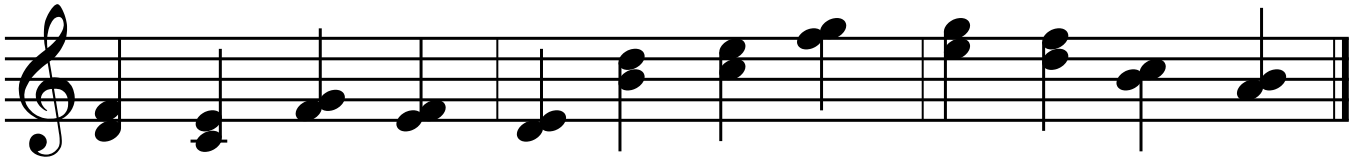

Copyright 2011 by Annette Mackey
This and other music by Annette Mackey may be downloaded at:
http://www.annettemackey.com