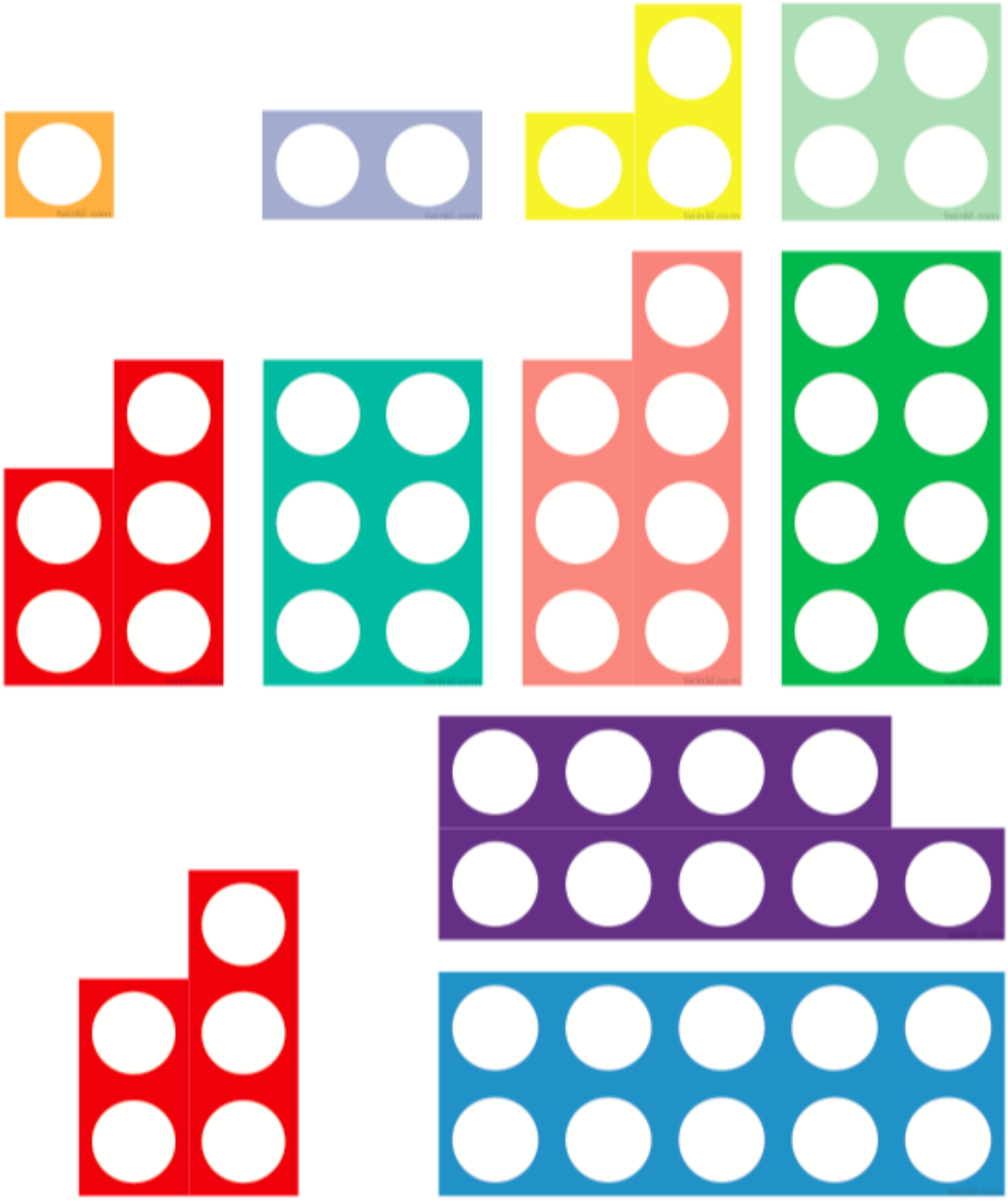

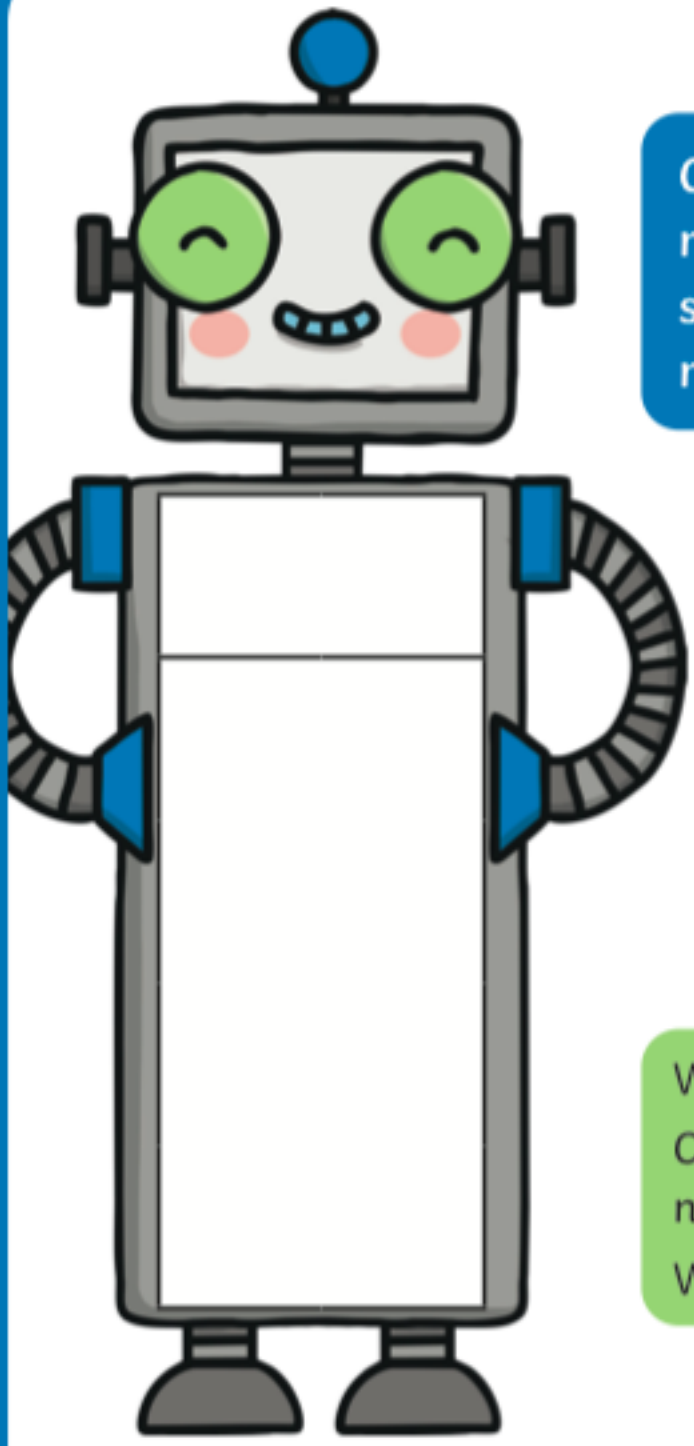

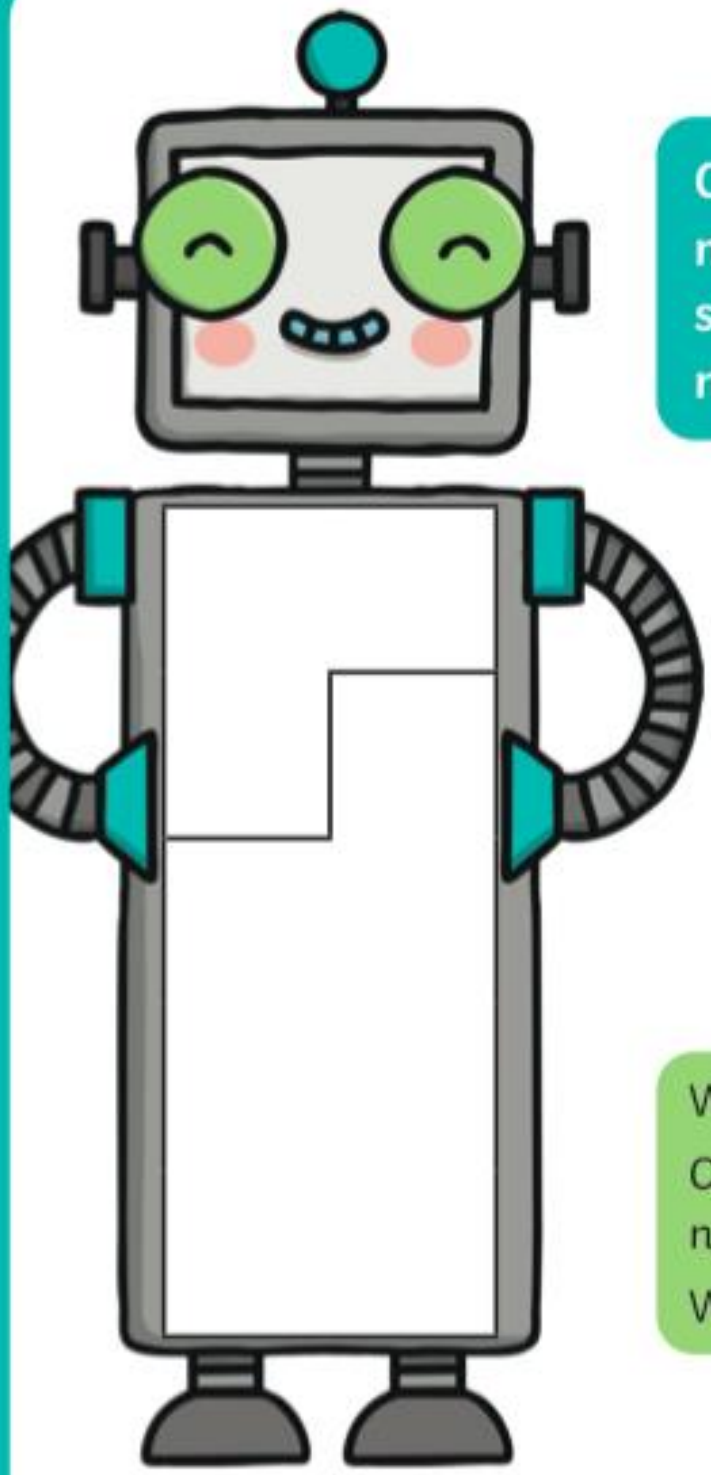

Can you find the matching number shapes to fill this number shape robot?

Which pieces did you use?

Can you write a number sentence?

What is the total?

☐ + ☐ = ☐

twinkl
visit twinkl.com

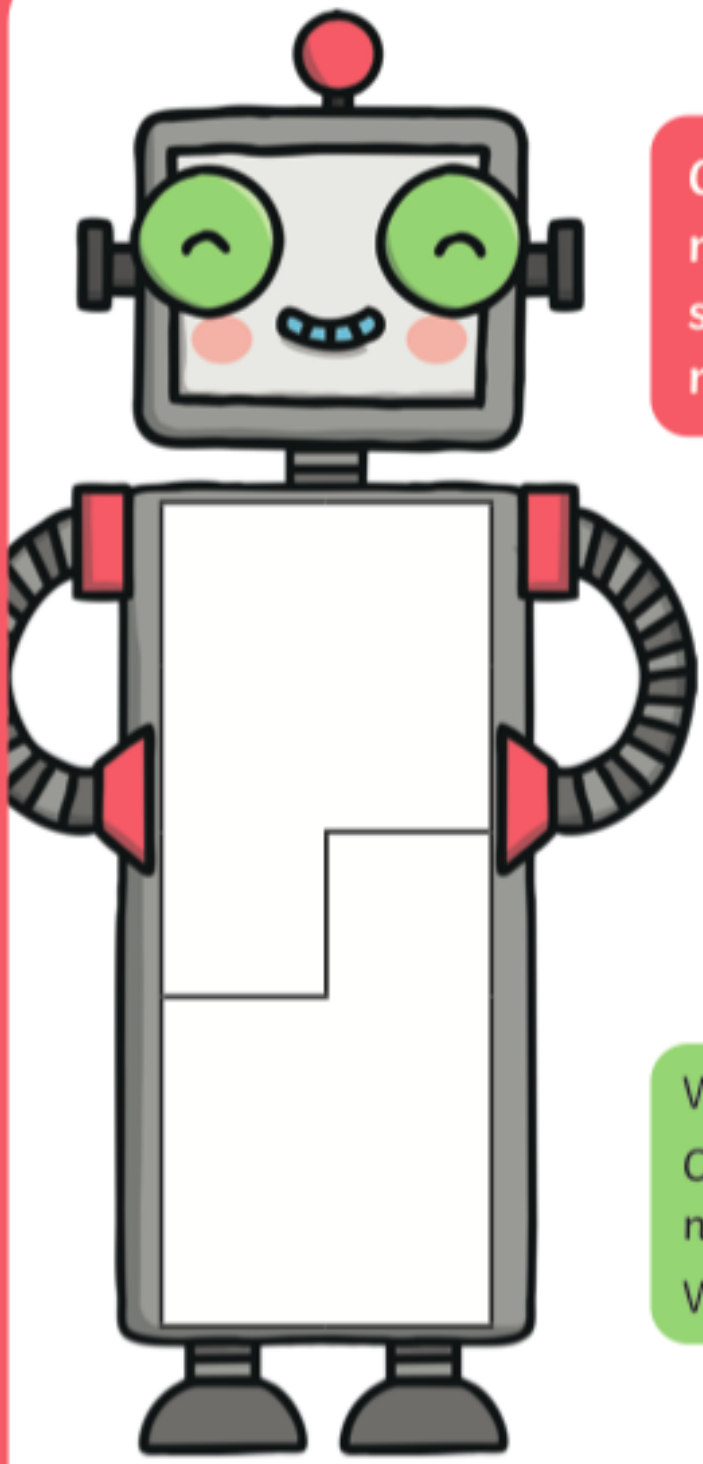

Can you find the matching number shapes to fill this number shape robot?

Which pieces did you use?

Can you write a number sentence?

What is the total?

☐ + ☐ = ☐

twinkl
visittwinkl.com

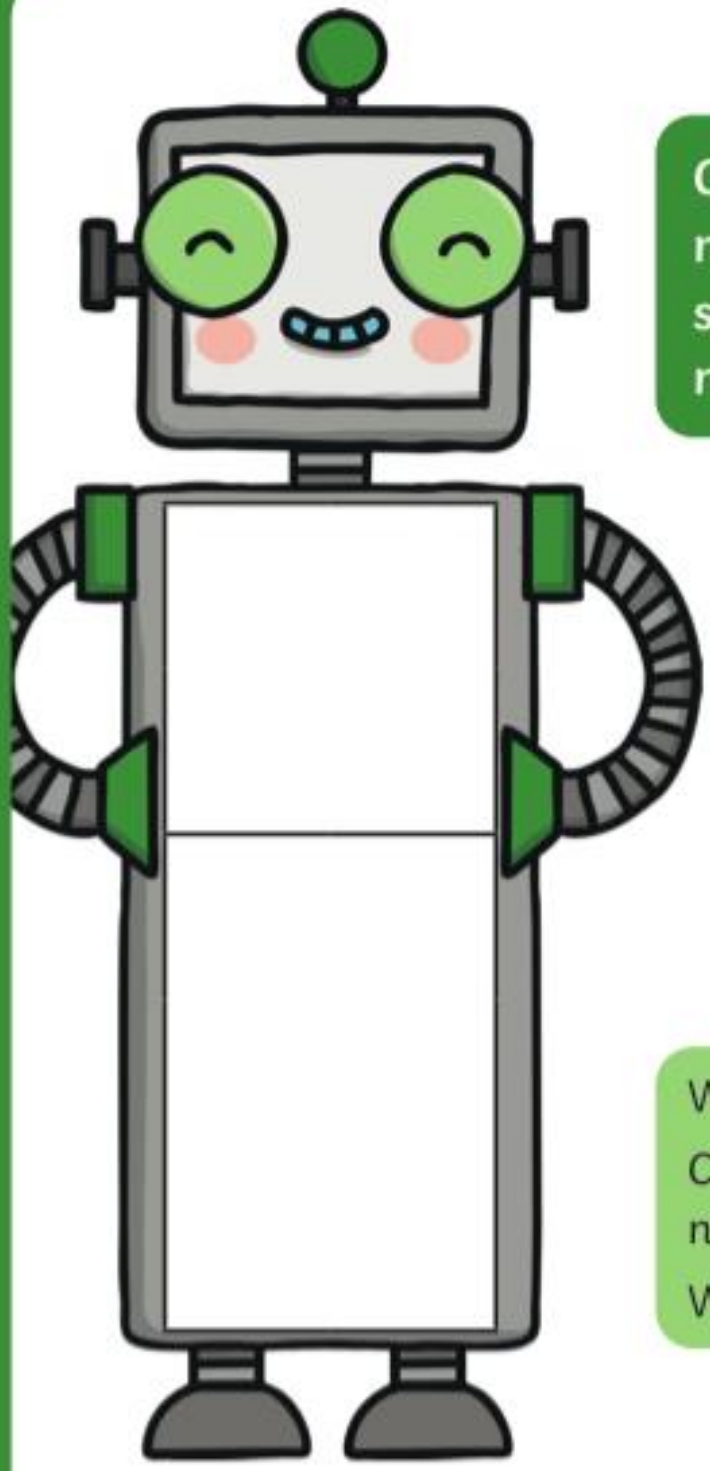

Can you find the matching number shapes to fill this number shape robot?

Which pieces did you use?

Can you write a number sentence?

What is the total?

☐ + ☐ = ☐

twinkl
visit twinkl.com

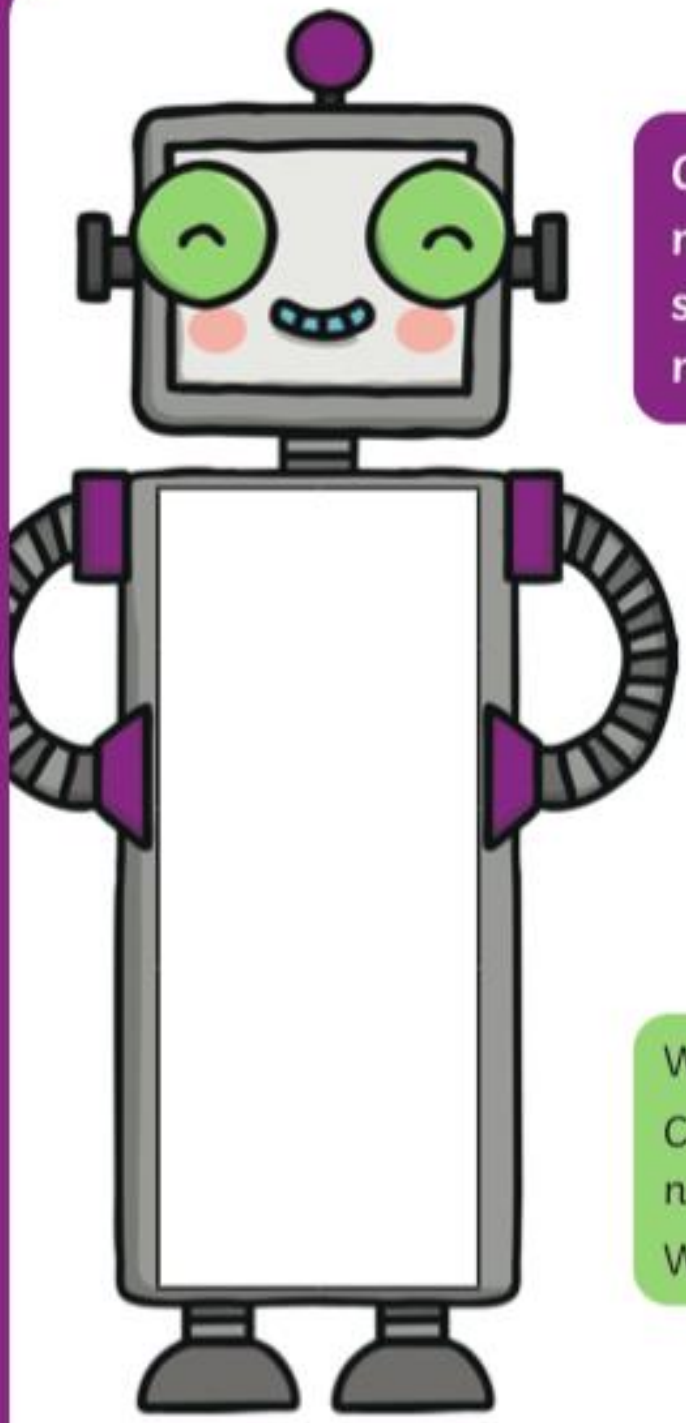

Can you find the matching number shapes to fill this number shape robot?

Which pieces did you use?

Can you write a number sentence?

What is the total?

☐ + ☐ = ☐

twinkl
visit twinkl.com

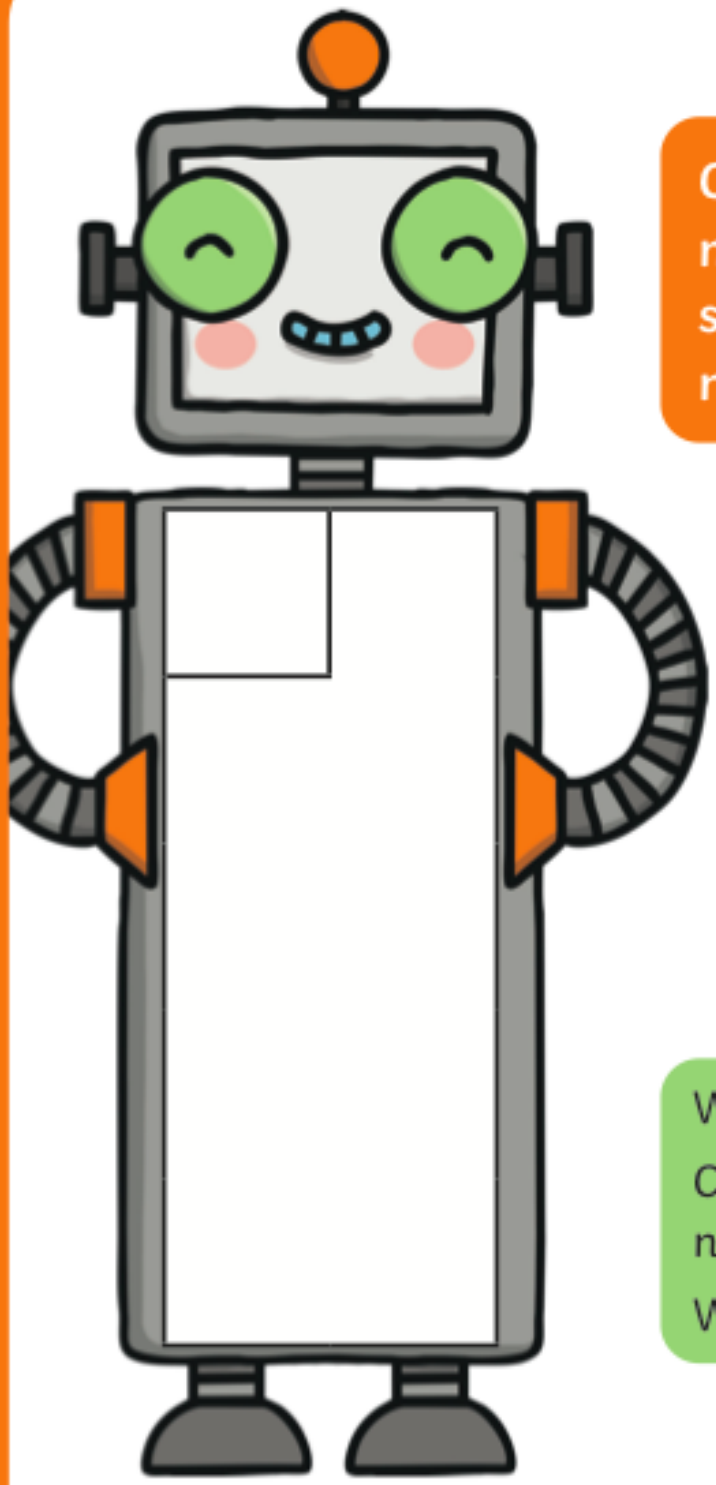

Can you find the matching number shapes to fill this number shape robot?

Which pieces did you use?

Can you write a number sentence?

What is the total?

☐ + ☐ = ☐

Can you find the matching number shapes to fill this number shape robot?

Which pieces did you use?

Can you write a number sentence?

What is the total?

☐ + ☐ = ☐

twinkl
visittwinkl.com