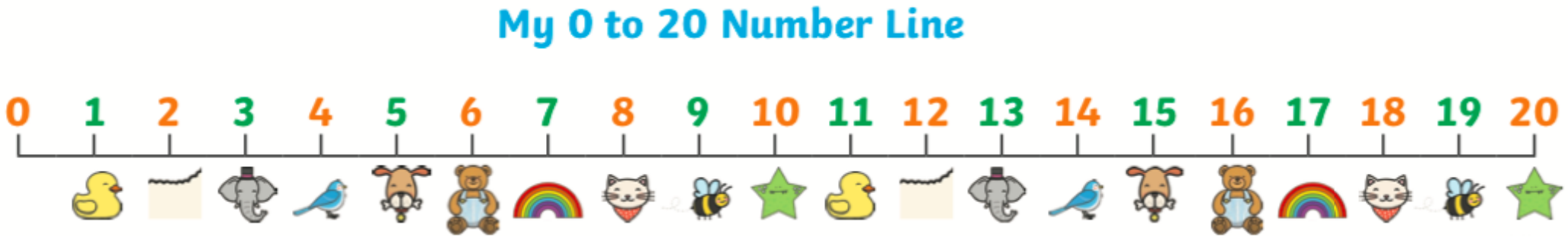

Have a go at working out these sums on your whiteboard…
Use your number line to help you- we are going to start at the first number and count the correct number of jumps, to see where we land!

3 + 7 =

2 + 6 =

6 + 4 =

1 + 4 =

4 + 5 =

8 + 1 =

5 + 3 =

7 + 2 =

How many ladybirds are there now? Lets count on from 5….

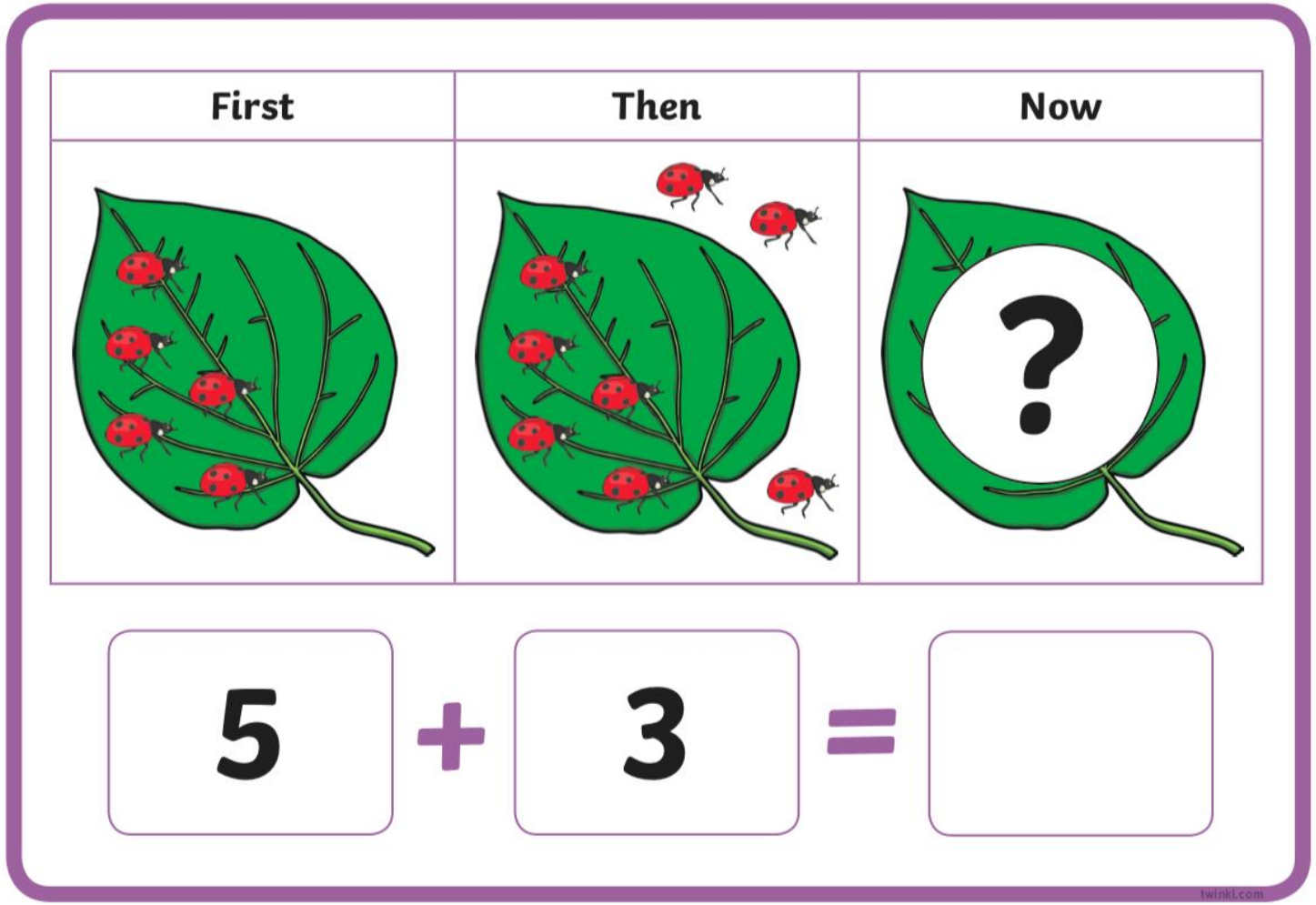

How many ladybirds are there now? Lets count on from 5….

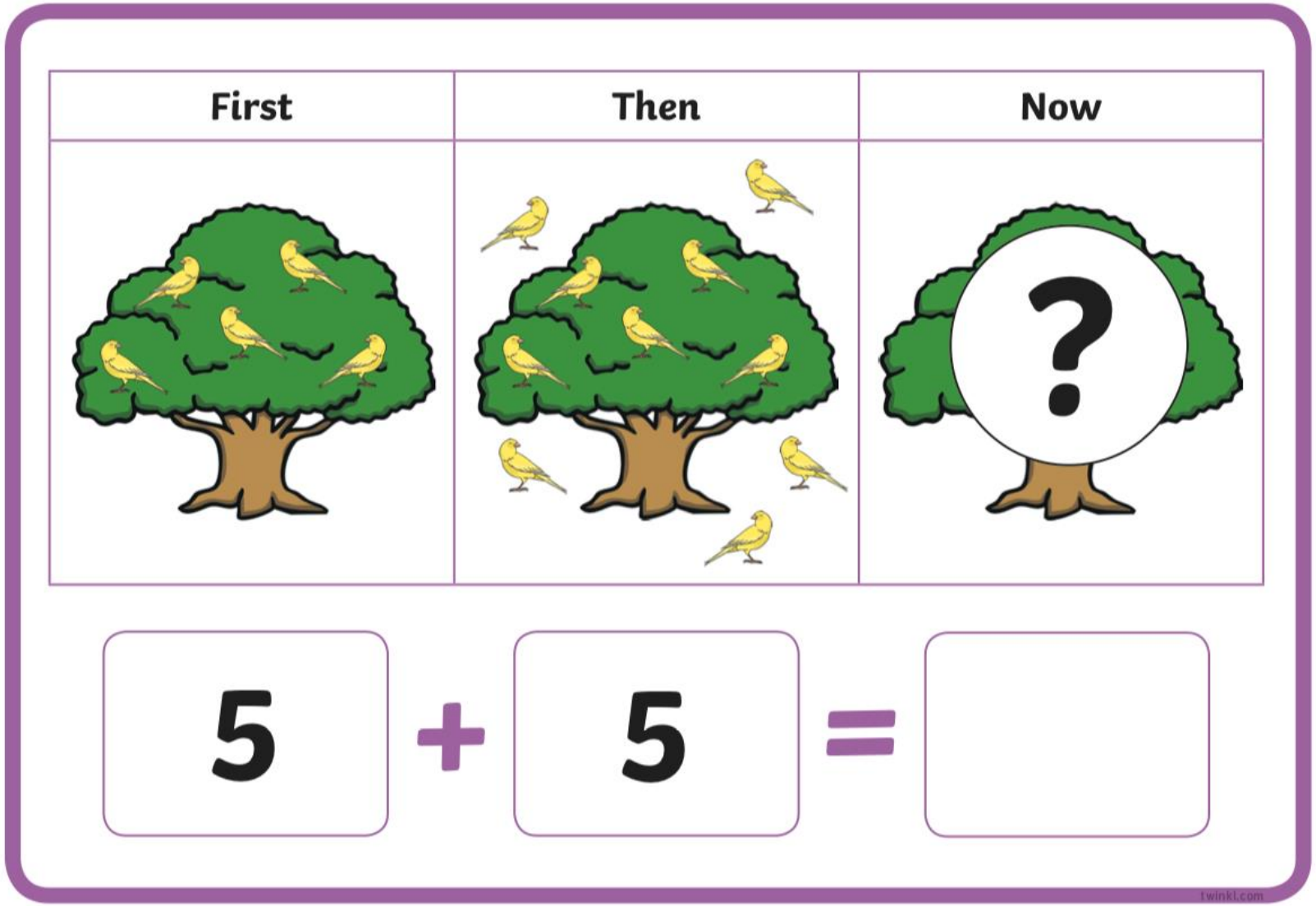

Let’s work this out together!

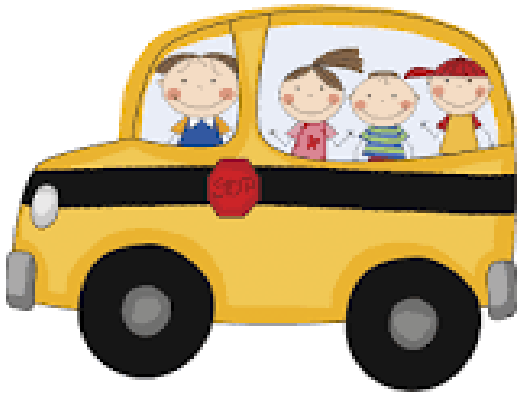

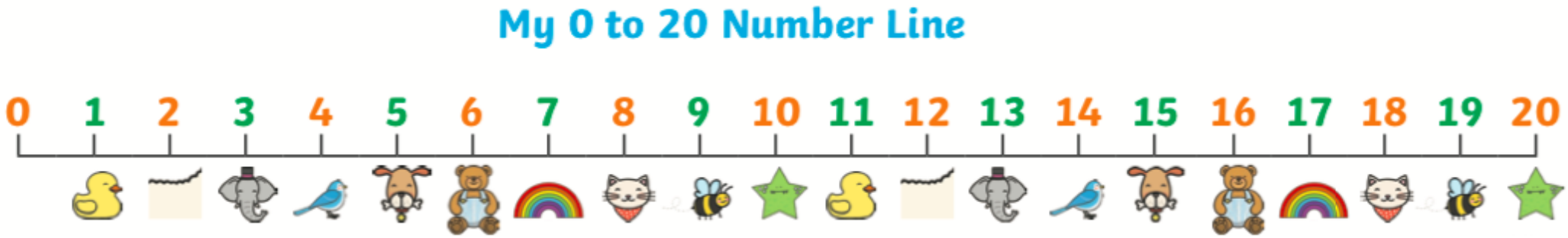

- There are 4 people on the school bus. The bus stops and 5 more people get on. How many people are on the bus now?

Let’s work this out together!

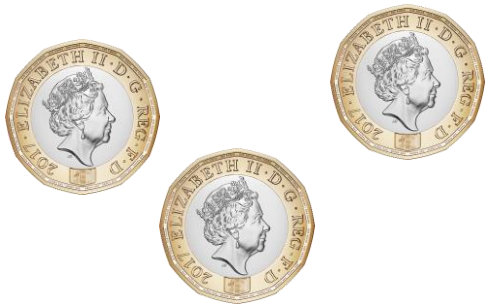

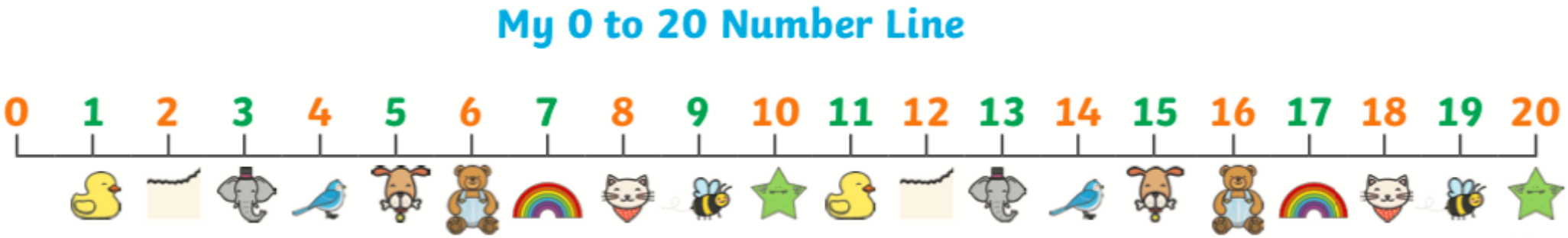

I have £3 in my piggy bank, then get given £5 by my dad. How many coins do I have now?

Let’s work this out together!

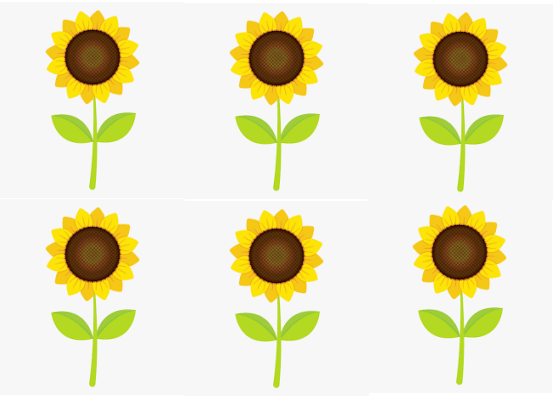

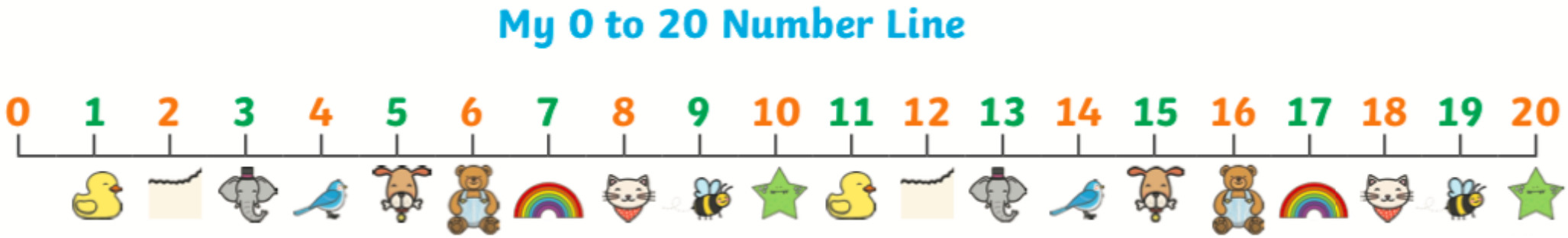

I have 6 sunflowers growing in my garden, then I plant 2 more seeds. How many flowers do I have now?

Let’s work this out together!

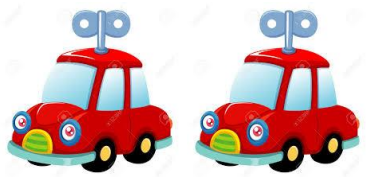

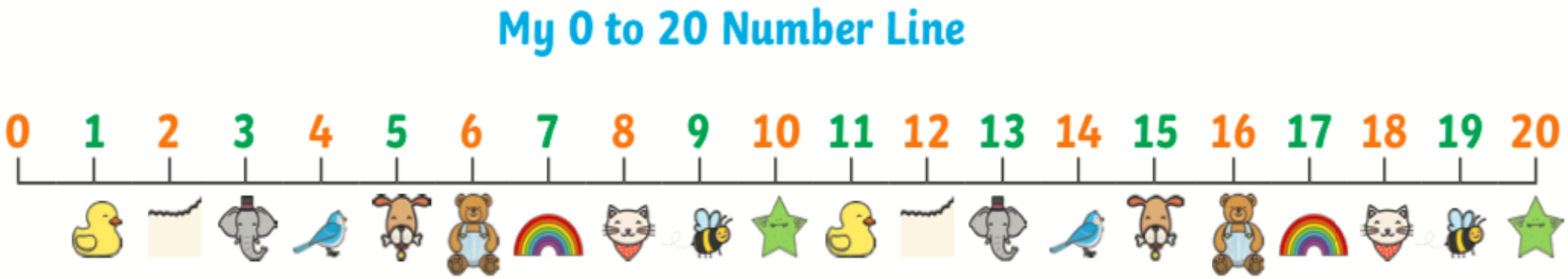

- I have 2 toy cars. I get 3 more toy cars for Christmas. How many do I have now?