Can you add the correct number of spots to each ladybird and then write the total?

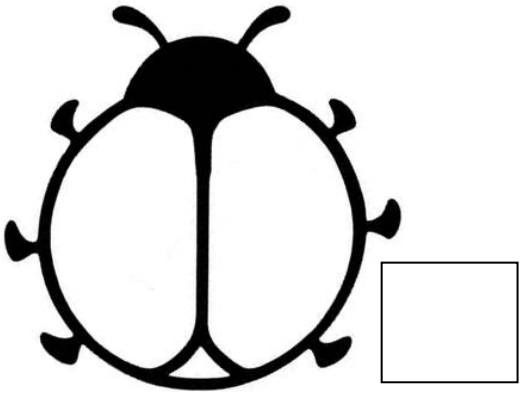	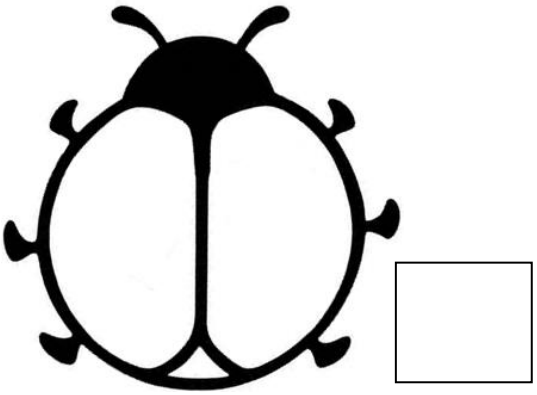
Double 5	Double 3
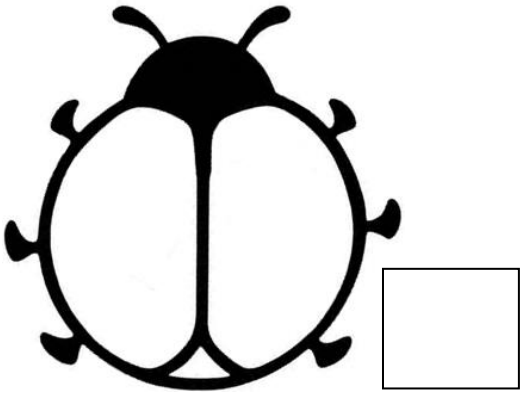	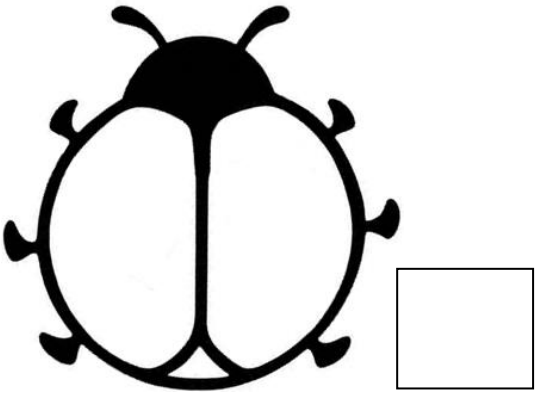
Double 7	Double 4

Can you write a number sentence to represent the doubles shown below?

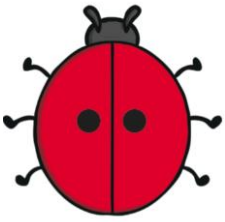

_____ + _____ =_____

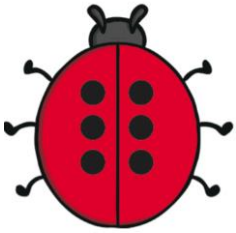

_____ + _____ = _____