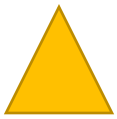 = 1 child

Football	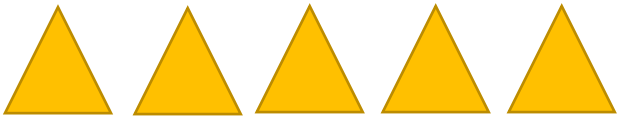
Tennis	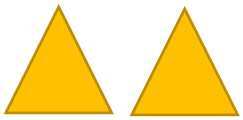
Basketball	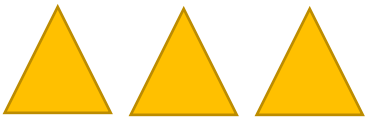
Hockey	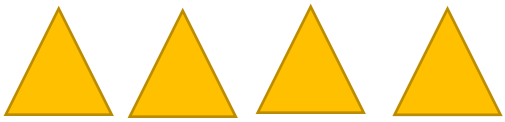
Swimming	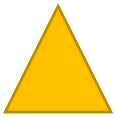

Which is the least popular sport? _____

Which is the most popular sport? _____

How many children voted for football and swimming? __ + __ = __

How many children voted for football and tennis? __ + __ = __

How many children voted for hockey, basketball and swimming?
__ + __ + __ = __

How many children voted for hockey, basketball and tennis? __ +
__ + __ = __

What title could you give this pictogram? _____

Birds spotted in the park

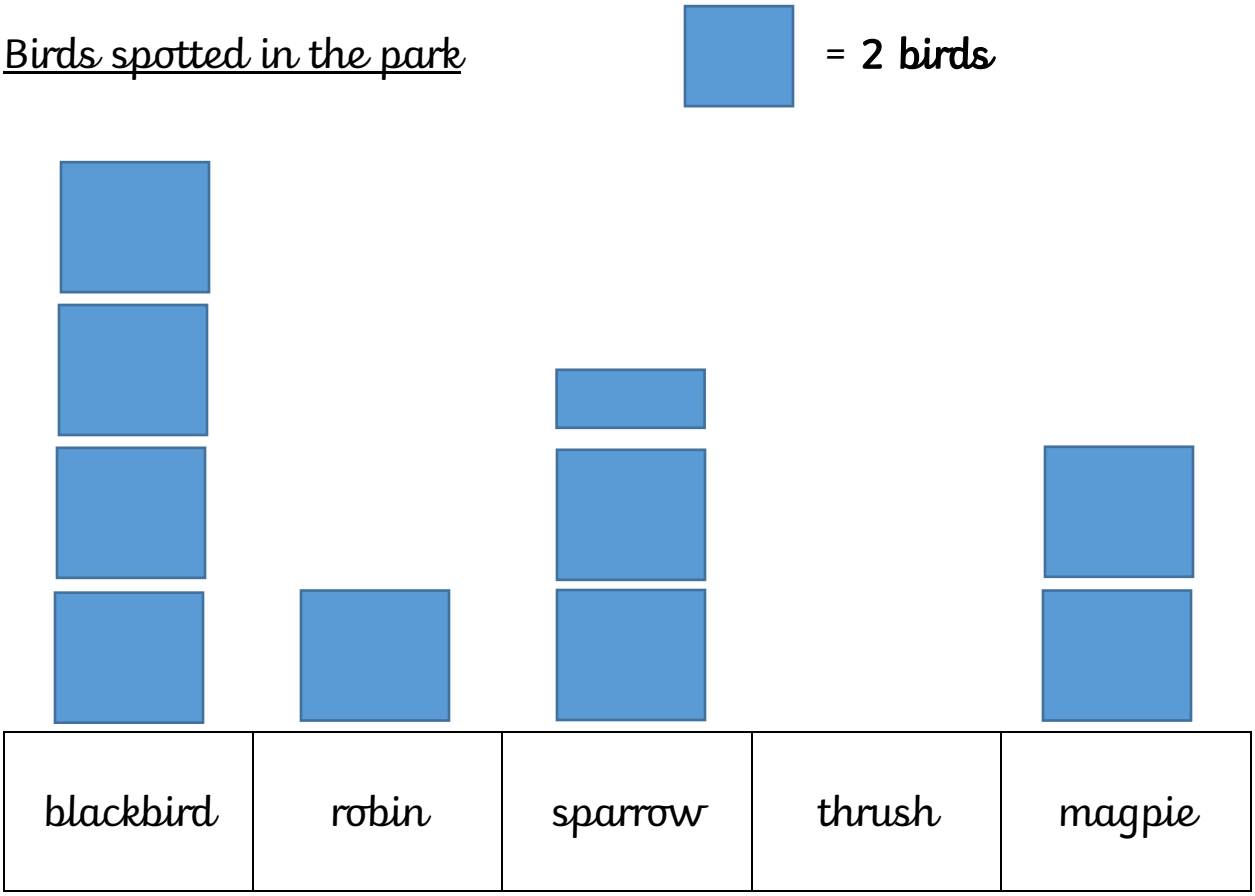

Find the difference between sparrows and robins. ___

Find the difference between blackbirds and robins. ___

Find the difference between blackbirds and magpies. ___

Find the difference between blackbirds and thrush. ___

What is the total number of birds? ___

How did you calculate this? _____

Can you think of your own question to ask a friend?

_____?